小4	角の大きさ　（２） 角度をはかる問題　レベルI	名前	月　日

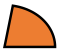
の角度を分度器ではかって、答えましょう。

1

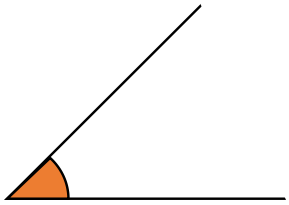

2

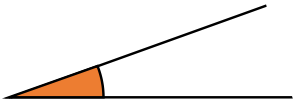

3

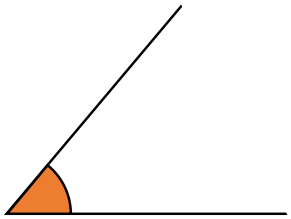

4

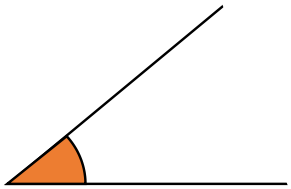

5

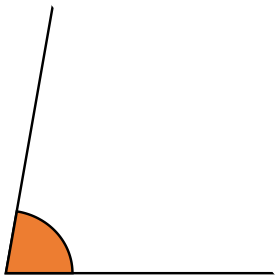

6

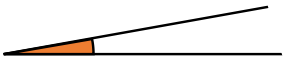

小4

角の大きさ　（２）

角度をはかる問題　レベル１

こたえ

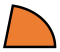
の角度を分度器ではかって、答えましょう。

1

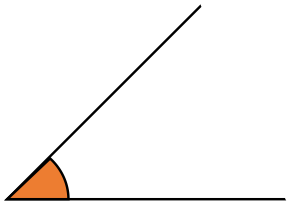

45°

2

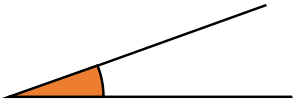

20°

3

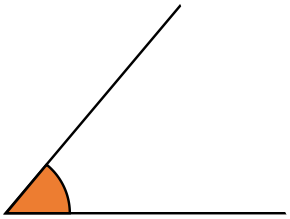

50°

4

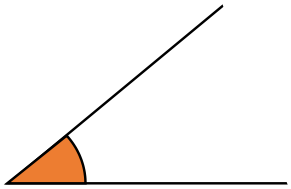

40°

5

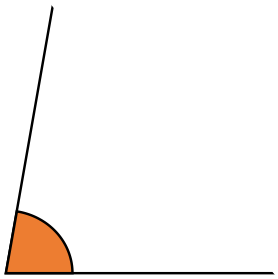

80°

6

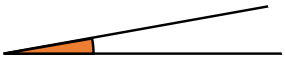

10°